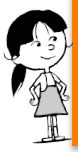

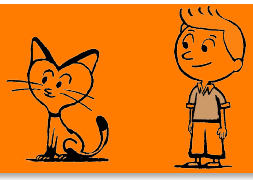

Géométrie

Fiche 2

Les solides

1

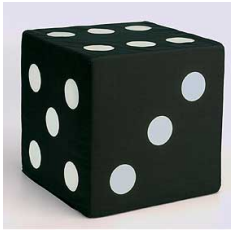

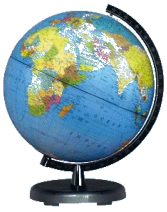

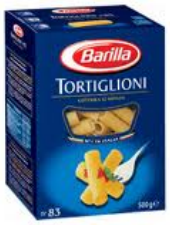

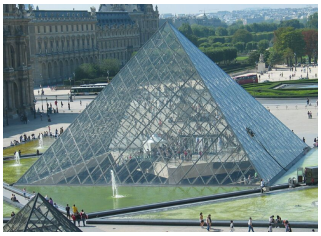

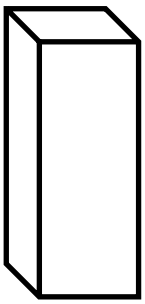

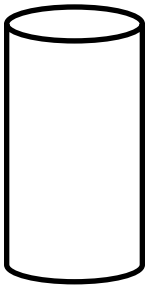

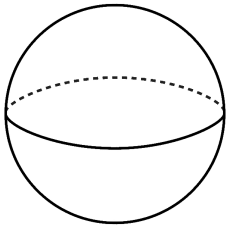

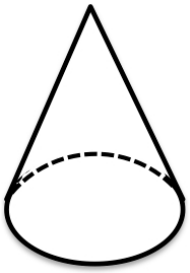

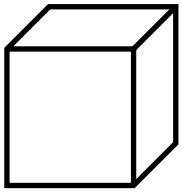

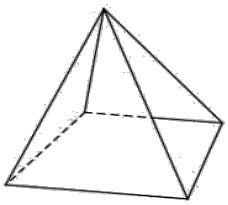

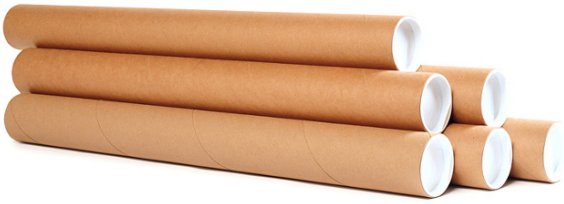

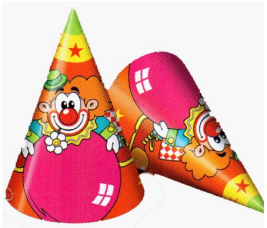

Je relie chaque objet à son solide.

2 Je relie chaque solide à son nom.

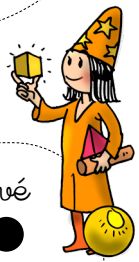

cube ● cylindre ● cône ● sphère ● pyramide ● pavé ●

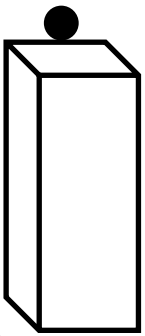

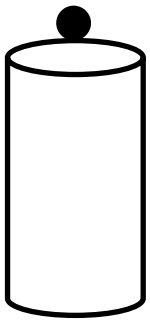

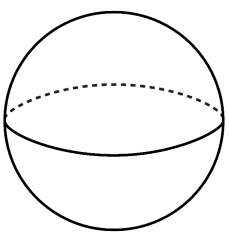

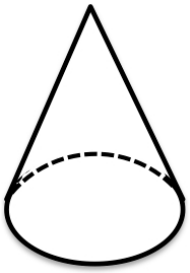

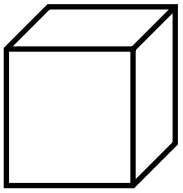

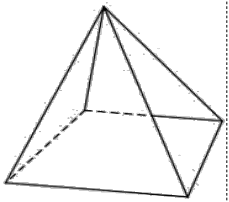

Boutdegomme.eklablog.com